Lesson 10: Writing and Interpreting Inequality Statements Involving Rational Numbers

Classwork

Opening Exercise

"The amount of money I have in my pocket is less than $5 but greater than $4."

a. One possible value for the amount of money in my pocket is _____.

b. Write an inequality statement comparing the possible value of the money in my pocket to $4.

c. Write an inequality statement comparing the possible value of the money in my pocket to $5.

Exercises 1–4

1.

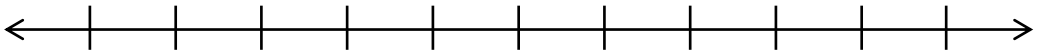

Graph your answer from the Opening Exercise, part (a) on the number line below.

2. Also graph the points associated with 4 and 5 on the number line.

3. Explain in words how the location of the three numbers on the number line supports the inequality statements you wrote in the Opening Exercise, parts (b) and (c).

4. Write one inequality statement that shows the relationship among all three numbers.

© 2014 Common Core, Inc. Some rights reserved. commoncore.org
This work is licensed under a Creative Commons Attribution-NonCommercial-ShareAlike 3.0 Unported License.

Example 1: Writing Inequality Statements Involving Rational Numbers

Write one inequality statement to show the relationship between the following shoe sizes: $10\frac{1}{2}$, 8, and 9.

a. From least to greatest:

b. From greatest to least:

Example 2: Interpreting Data and Writing Inequality Statements

Mary is comparing the rainfall totals for May, June, and July. The data is reflected in the table below. Fill in the blanks below to create inequality statements that compare the *Changes in Total Rainfall* for each month (the right-most column of the table).

Month	This Year's Total Rainfall (in inches)	Last Year's Total Rainfall (in inches)	Change in Total Rainfall from last year to this year (in inches)
May	2.3	3.7	-1.4
June	3.8	3.5	0.3
July	3.7	3.2	0.5

Write one inequality to order the Changes in Total Rainfall _____ _____

From least to greatest From greatest to least

In this case, does the greatest number indicate the greatest change in rainfall? Explain.

© 2014 Common Core, Inc. Some rights reserved. commoncore.org
This work is licensed under a Creative Commons Attribution-NonCommercial-ShareAlike 3.0 Unported License.

Exercises 5–8

5. Mark's favorite football team lost yards on two back-to-back plays. They lost 3 yards on the first play. They lost 1 yard on the second play. Write an inequality statement using integers to compare the forward progress made on each play.

6. Sierra had to pay the school for two textbooks that she lost. One textbook cost $\$55$ and the other cost $\$75$. Her mother wrote two separate checks for each expense. Write two integers that represent the change to her mother's checking account balance. Then write an inequality statement that shows the relationship between these two numbers.

7. Jason ordered the numbers -70, -18, and -18.5 from least to greatest by writing the following statement: $-18 < -18.5 < -70$.

   Is this a true statement? Explain.

8. Write a real-world situation that is represented by the following inequality: $-19 < 40$. Explain the position of the numbers on a number line.

© 2014 Common Core, Inc. Some rights reserved. commoncore.org
This work is licensed under a Creative Commons Attribution-NonCommercial-ShareAlike 3.0 Unported License.

Exercise 9: A Closer Look at the Sprint

9. Look at the following two examples from the Sprint.

$\square$	<	$\square$	<	$\square$
$-\frac{1}{4}, -1, 0$				
$\square$	>	$\square$	>	$\square$
$-\frac{1}{4}, -1, 0$				

a. Fill in the numbers in the correct order.

b. Explain how the position of the numbers on the number line supports the inequality statements you created.

c. Create a new pair of *greater than* and *less than* inequality statements using three other rational numbers.

© 2014 Common Core, Inc. Some rights reserved. commoncore.org
This work is licensed under a Creative Commons Attribution-NonCommercial-ShareAlike 3.0 Unported License.

Problem Set

For each of the relationships described below, write an inequality that relates the rational numbers.

1. Seven feet below sea level is farther below sea level than $4\frac{1}{2}$ feet below sea level.

2. Sixteen degrees Celsius is warmer than zero degrees Celsius.

3. Three and one-half yards of fabric is less than five and one-half yards of fabric.

4. A loss of $\$500$ in the stock market is worse than a gain of $\$200$ in the stock market.

5. A test score of 64 is worse than a test score of 65, and a test score of 65 is worse than a test score of $67\frac{1}{2}$.

6. In December the total snowfall was 13.2 inches, which is more than the total snowfall in October and November, which was 3.7 inches and 6.15 inches, respectively.

For each of the following, use the information given by the inequality to describe the relative position of the numbers on a horizontal number line.

7. $-0.2 < -0.1$

8. $8\frac{1}{4} > -8\frac{1}{4}$

9. $-2 < 0 < 5$

10. $-99 > -100$

11. $-7.6 < -7\frac{1}{2} < -7$

Fill in the blanks with numbers that correctly complete each of the statements.

12. Three integers between -4 and 0 ____ $<$ ____ $<$ ____

13. Three rational numbers between 16 and 15 ____ $<$ ____ $<$ ____

14. Three rational numbers between -1 and -2 ____ $<$ ____ $<$ ____

15. Three integers between 2 and -2 ____ $<$ ____ $<$ ____

© 2014 Common Core, Inc. Some rights reserved. commoncore.org
This work is licensed under a Creative Commons Attribution-NonCommercial-ShareAlike 3.0 Unported License.