Lesson 10: Sequences of Rigid Motions

Classwork

Exercises

1.

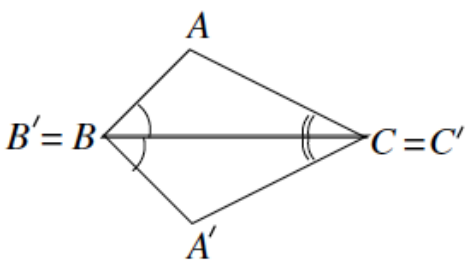

In the following picture, triangle ABC can be traced onto a transparency and mapped onto triangle $A'B'C'$. Which basic rigid motion, or sequence of, would map one triangle onto the other?

2.

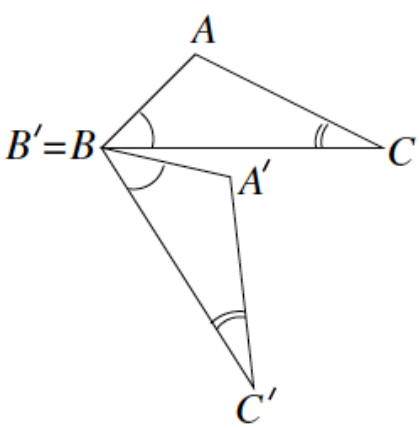

In the following picture, triangle ABC can be traced onto a transparency and mapped onto triangle $A'B'C'$. Which basic rigid motion, or sequence of, would map one triangle onto the other?

© 2014 Common Core, Inc. Some rights reserved. commoncore.org
This work is licensed under a Creative Commons Attribution-NonCommercial-ShareAlike 3.0 Unported License.

3.

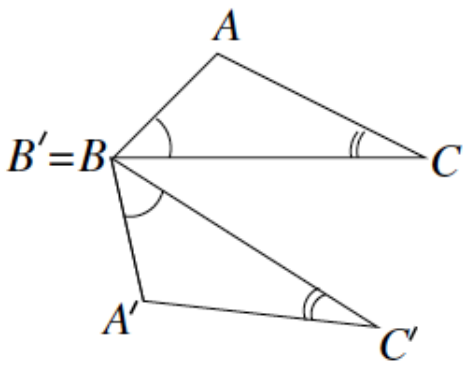

In the following picture, triangle ABC can be traced onto a transparency and mapped onto triangle $A'B'C'$.

   Which basic rigid motion, or sequence of, would map one triangle onto the other?

4. In the following picture, we have two pairs of triangles. In each pair, triangle ABC can be traced onto a transparency and mapped onto triangle $A'B'C'$.

   Which basic rigid motion, or sequence of, would map one triangle onto the other?

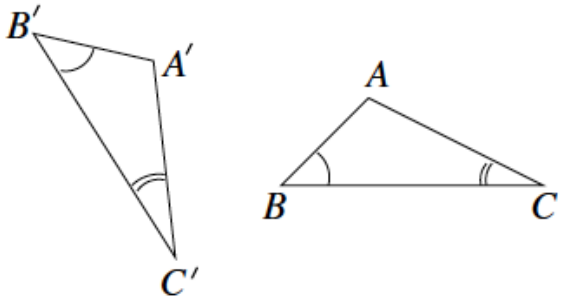

   Scenario 1:

   Scenario 2:

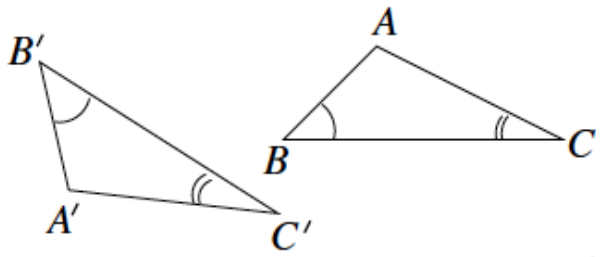

© 2014 Common Core, Inc. Some rights reserved. commoncore.org
This work is licensed under a Creative Commons Attribution-NonCommercial-ShareAlike 3.0 Unported License.

5.

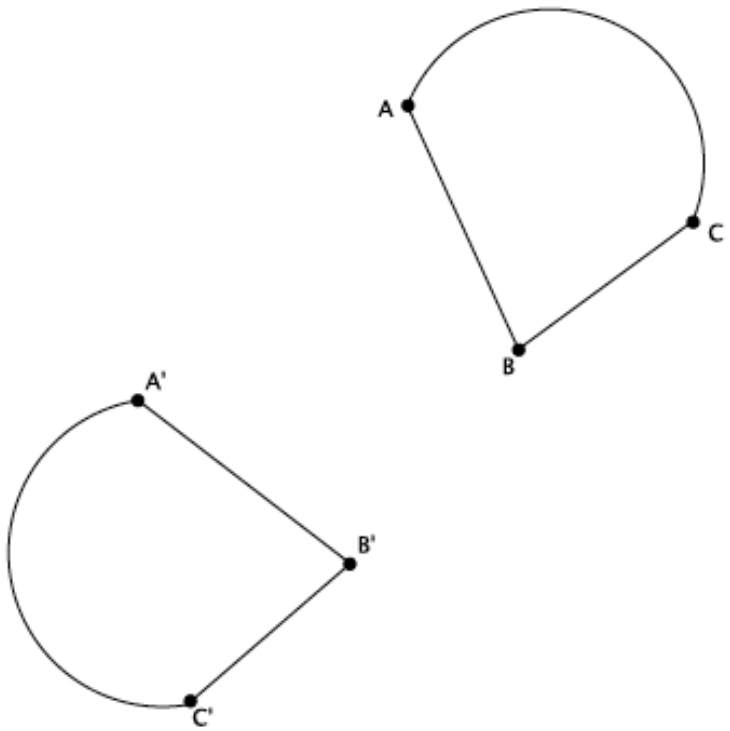

Let two figures ABC and $A'B'C'$ be given so that the length of curved segment AC equals the length of curved segment $A'C'$, $|\angle B| = |\angle B'| = 80°$, and $|AB| = |A'B'| = 5$. With clarity and precision, describe a sequence of rigid motions that would map figure ABC onto figure $A'B'C'$.

© 2014 Common Core, Inc. Some rights reserved. commoncore.org
This work is licensed under a Creative Commons Attribution-NonCommercial-ShareAlike 3.0 Unported License.

Problem Set

1.

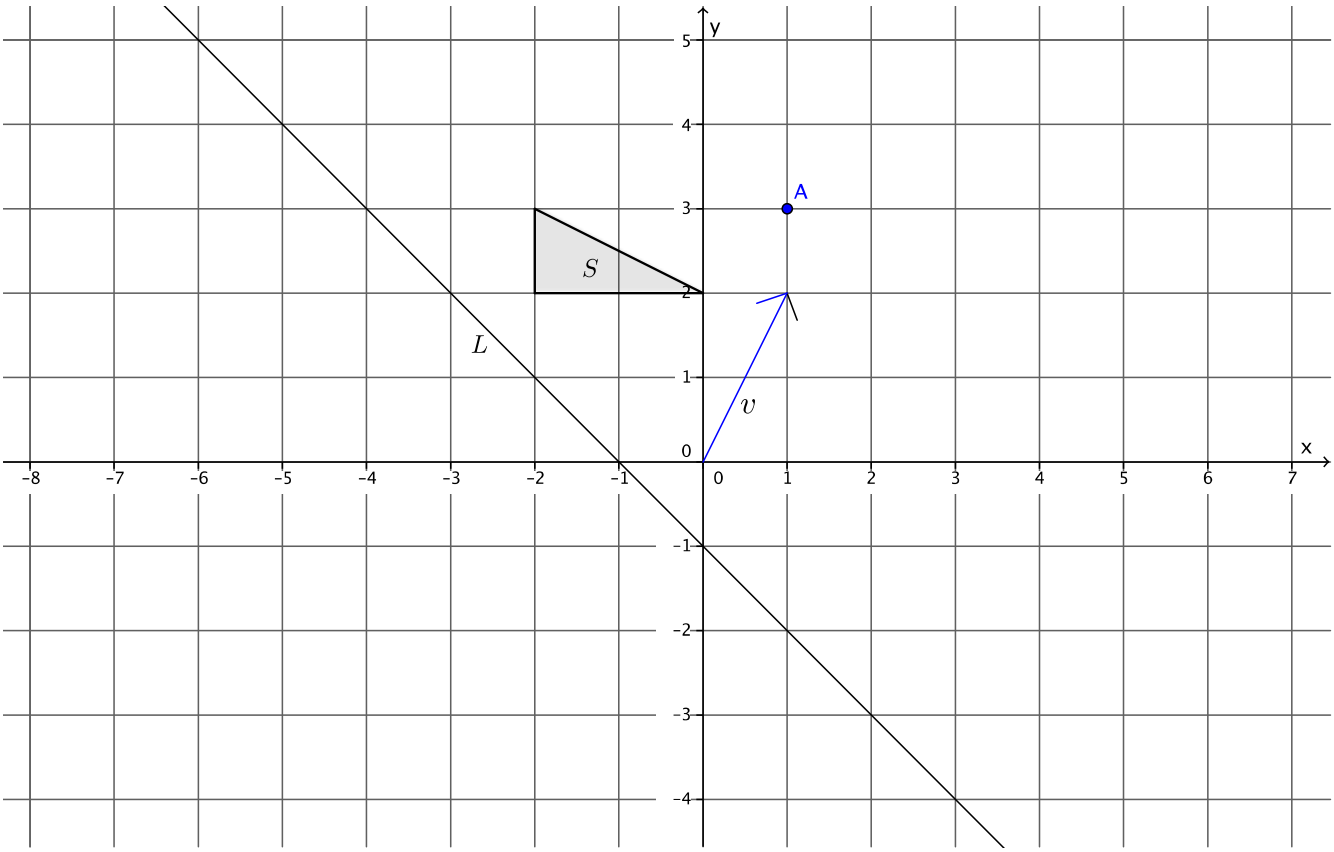

Let there be the translation along vector $\vec{v}$, let there be the rotation around point A, -90 degrees (clockwise), and let there be the reflection across line L. Let S be the figure as shown below. Show the location of S after performing the following sequence: a translation followed by a rotation followed by a reflection.

2. Would the location of the image of S in the previous problem be the same if the translation was performed last instead of first, i.e., does the sequence: translation followed by a rotation followed by a reflection equal a rotation followed by a reflection followed by a translation? Explain.

© 2014 Common Core, Inc. Some rights reserved. commoncore.org
This work is licensed under a Creative Commons Attribution-NonCommercial-ShareAlike 3.0 Unported License.

3.

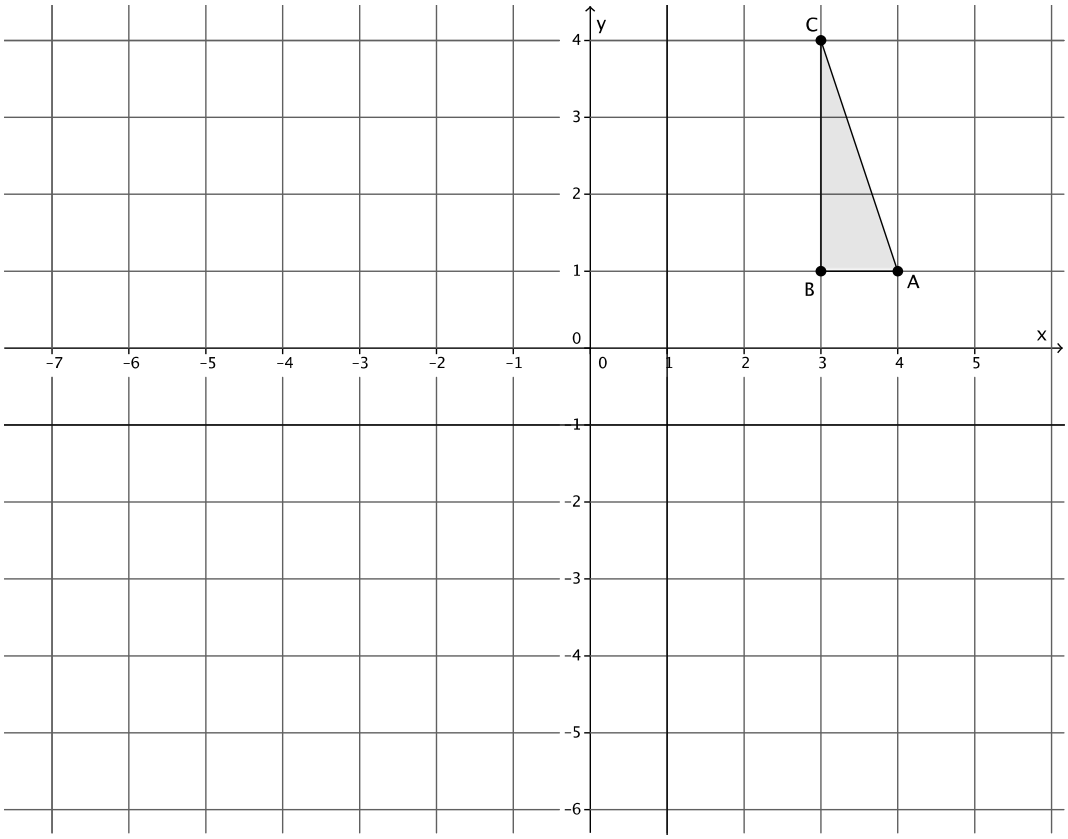

Use the same coordinate grid to complete parts (a)–(c).

a. Reflect triangle ABC across the vertical line, parallel to the y-axis, going through point $(1, 0)$. Label the transformed points A, B, C as A', B', C', respectively.

b. Reflect triangle $A'B'C'$ across the horizontal line, parallel to the x-axis going through point $(0, -1)$. Label the transformed points of A', B', C' as A'', B'', C'', respectively.

c. Is there a single rigid motion that would map triangle ABC to triangle $A''B''C''$?

© 2014 Common Core, Inc. Some rights reserved. commoncore.org
This work is licensed under a Creative Commons Attribution-NonCommercial-ShareAlike 3.0 Unported License.