Lesson 15: The Slope of a Non-Vertical Line

Classwork

Opening Exercise

Example:

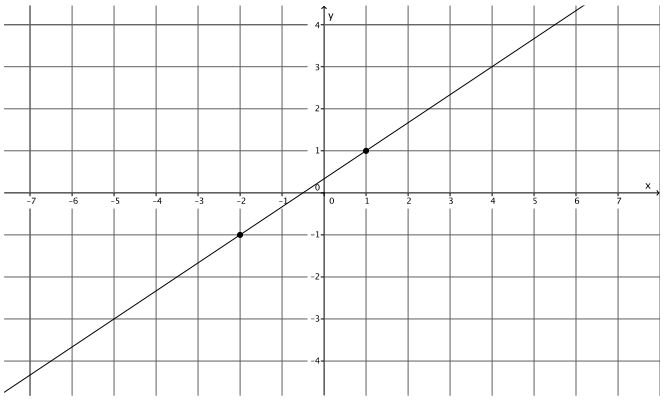

Graph A

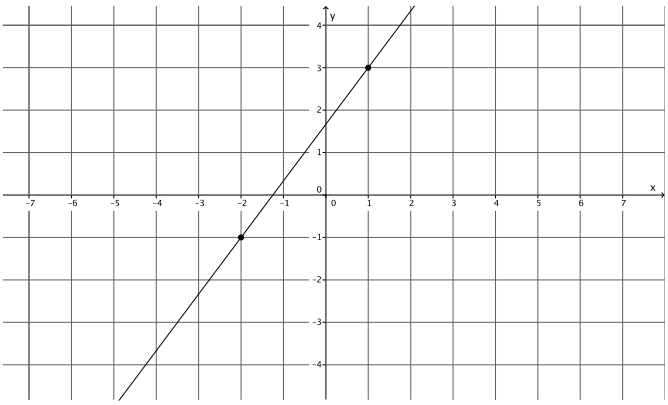

Graph B

a. Which graph is steeper?

b. Write directions that explain how to move from one point on the graph to the other for both Graph A and Graph B.

c. Write the directions from part (b) as ratios, and then compare the ratios. How does this relate to which graph was steeper in part (a)?

© 2014 Common Core, Inc. Some rights reserved. commoncore.org
This work is licensed under a Creative Commons Attribution-NonCommercial-ShareAlike 3.0 Unported License.

Pair 1:

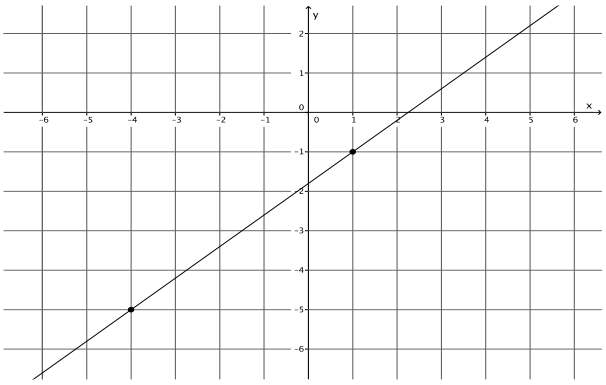

Graph A

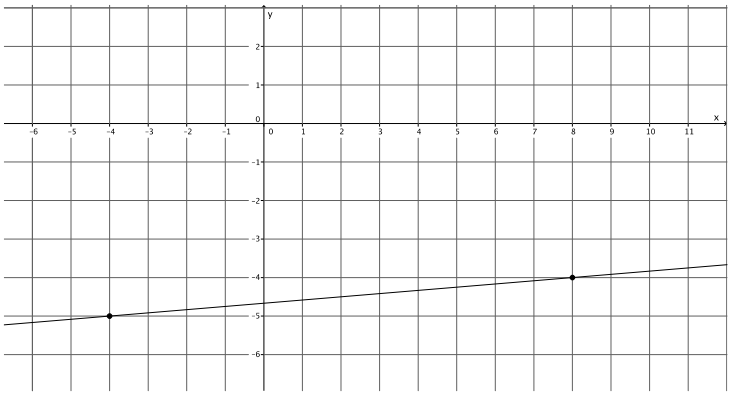

Graph B

a. Which graph is steeper?

b. Write directions that explain how to move from one point on the graph to the other for both Graph A and Graph B.

c. Write the directions from part (b) as ratios, and then compare the ratios. How does this relate to which graph was steeper in part (a)?

© 2014 Common Core, Inc. Some rights reserved. commoncore.org
This work is licensed under a Creative Commons Attribution-NonCommercial-ShareAlike 3.0 Unported License.

Pair 2:

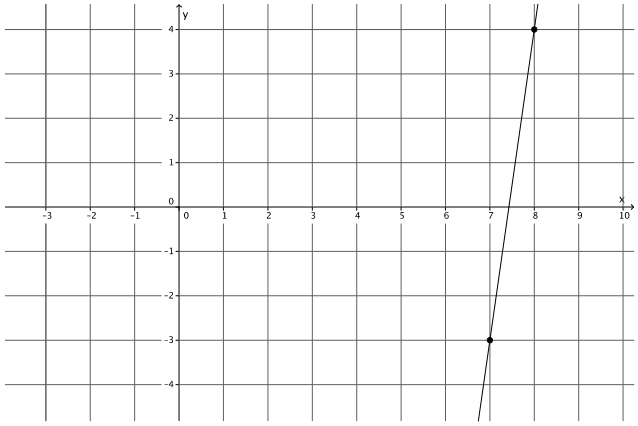

Graph A

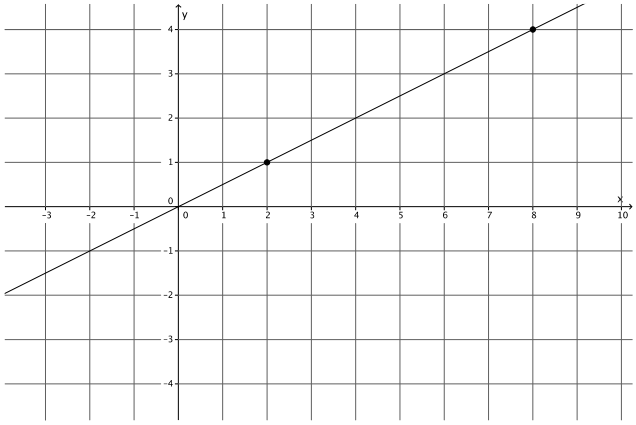

Graph B

a. Which graph is steeper?

b. Write directions that explain how to move from one point on the graph to the other for both Graph A and Graph B.

c. Write the directions from part (b) as ratios, and then compare the ratios. How does this relate to which graph was steeper in part (a)?

© 2014 Common Core, Inc. Some rights reserved. commoncore.org
This work is licensed under a Creative Commons Attribution-NonCommercial-ShareAlike 3.0 Unported License.

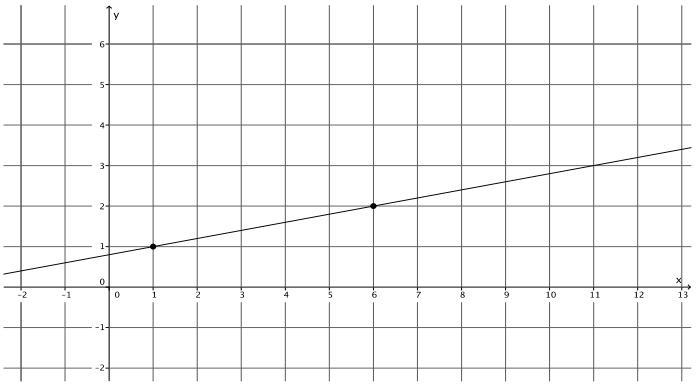

Graph A

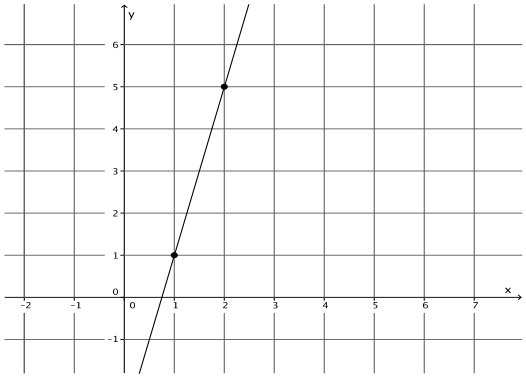

Graph B

Pair 3:

a. Which graph is steeper?

b. Write directions that explain how to move from one point on the graph to the other for both Graph A and Graph B.

c. Write the directions from part (b) as ratios, and then compare the ratios. How does this relate to which graph was steeper in part (a)?

© 2014 Common Core, Inc. Some rights reserved. commoncore.org
This work is licensed under a Creative Commons Attribution-NonCommercial-ShareAlike 3.0 Unported License.

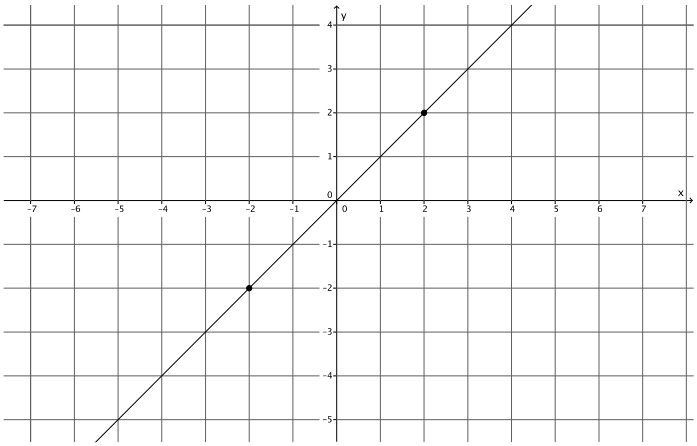

Graph A

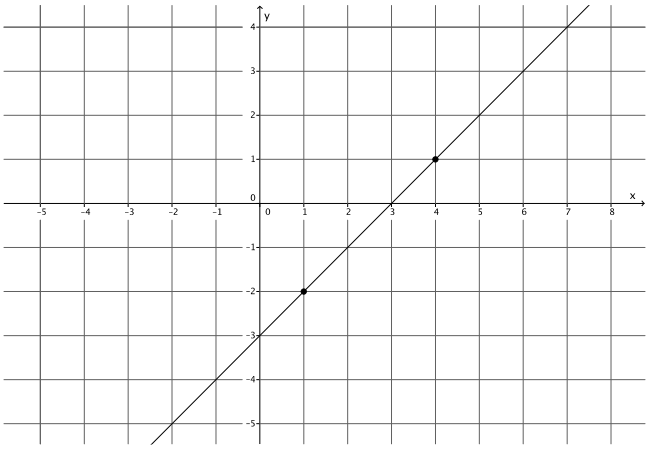

Graph B

Pair 4:

a. Which graph is steeper?

b. Write directions that explain how to move from one point on the graph to the other for both Graph A and Graph B.

c. Write the directions from part (b) as ratios, and then compare the ratios. How does this relate to which graph was steeper in part (a)?

© 2014 Common Core, Inc. Some rights reserved. commoncore.org
This work is licensed under a Creative Commons Attribution-NonCommercial-ShareAlike 3.0 Unported License.

Exercises

Use your transparency to find the slope of each line if needed.

1.

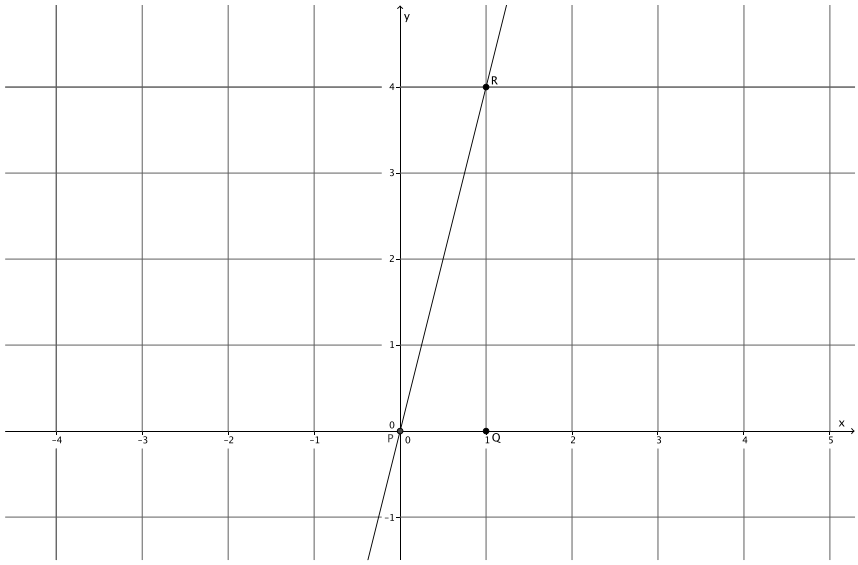

What is the slope of this non-vertical line?

2.

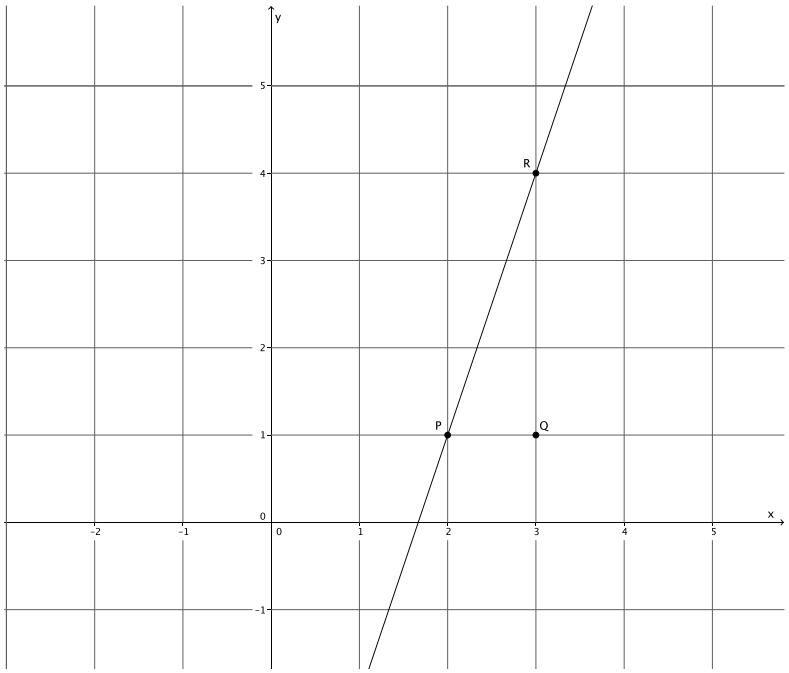

What is the slope of this non-vertical line?

© 2014 Common Core, Inc. Some rights reserved. commoncore.org
This work is licensed under a Creative Commons Attribution-NonCommercial-ShareAlike 3.0 Unported License.

3. Which of the lines in Exercises 1 and 2 is steeper? Compare the slopes of each of the lines. Is there a relationship between steepness and slope?

4.

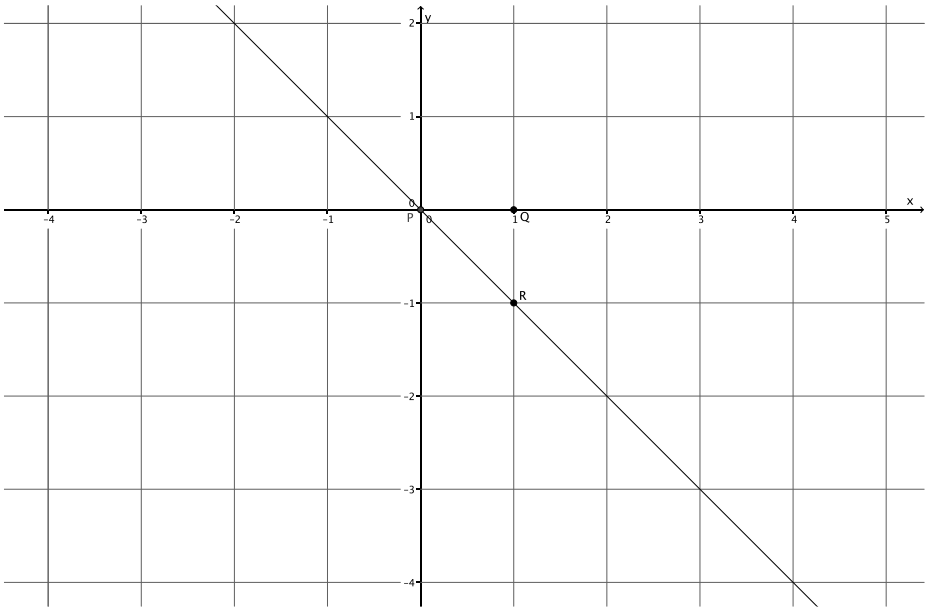

What is the slope of this non-vertical line?

© 2014 Common Core, Inc. Some rights reserved. commoncore.org
This work is licensed under a Creative Commons Attribution-NonCommercial-ShareAlike 3.0 Unported License.

5.

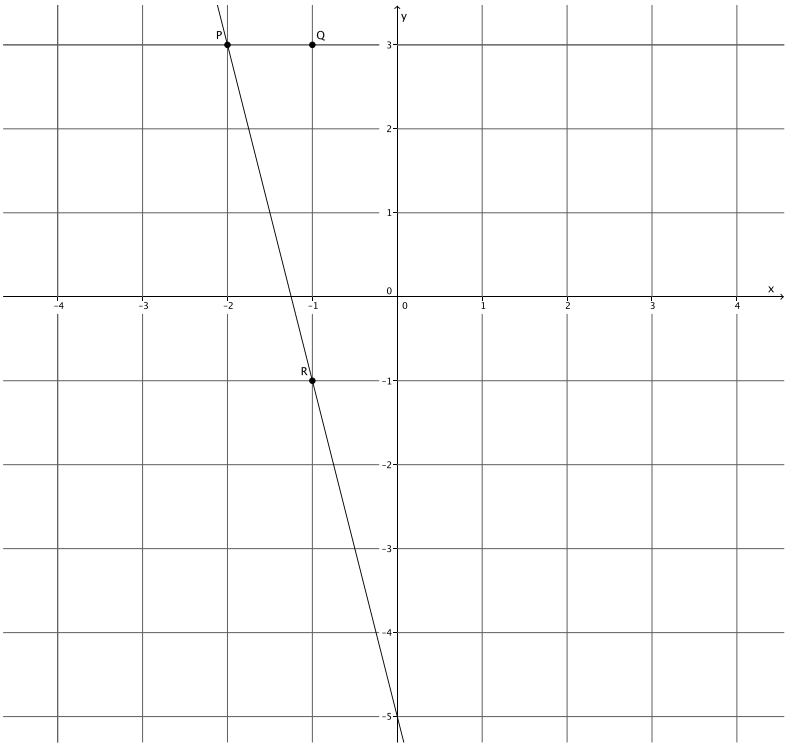

What is the slope of this non-vertical line?

6.

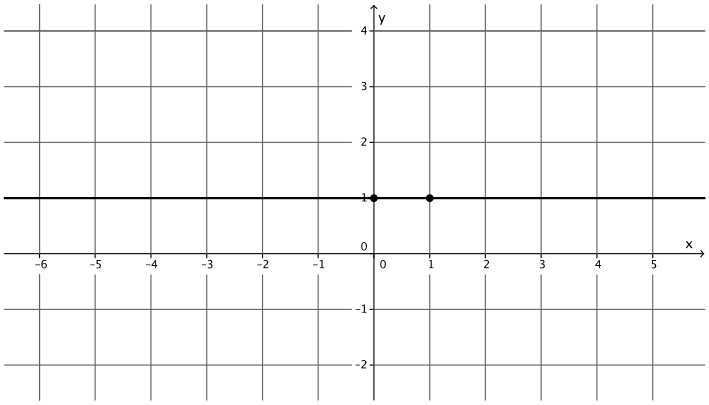

What is the slope of this non-vertical line?

© 2014 Common Core, Inc. Some rights reserved. commoncore.org
This work is licensed under a Creative Commons Attribution-NonCommercial-ShareAlike 3.0 Unported License.

Lesson Summary

Slope is a number that describes the steepness of a line. Slope is represented by the symbol m.

Lines that are left-to-right inclining have a positive slope, as shown below.

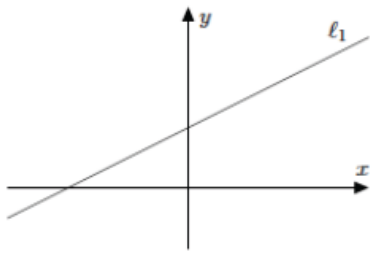

Lines that are left-to-right declining have a negative slope, as shown below.

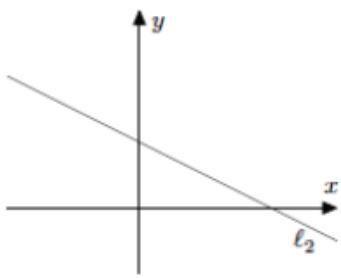

Determine the slope of a line when the horizontal distance between points is fixed at 1 by translating point Q to the origin of the graph, and then identifying the y-coordinate of point R; by definition, that number is the slope of the line.

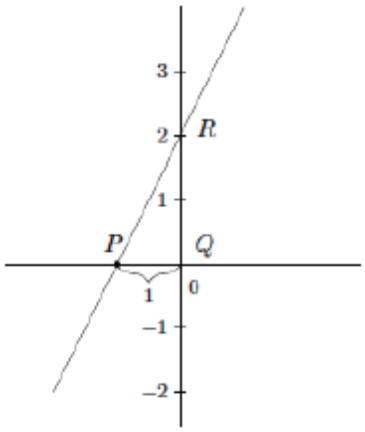

The slope of the line shown below is 2, so $m = 2$, because point R is at 2 on the y-axis.

© 2014 Common Core, Inc. Some rights reserved. commoncore.org
This work is licensed under a Creative Commons Attribution-NonCommercial-ShareAlike 3.0 Unported License.

Problem Set

1.

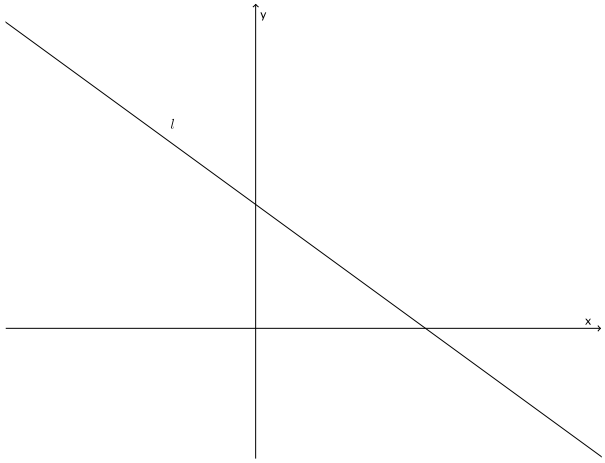

Does the graph of the line shown below have a positive or negative slope? Explain.

2.

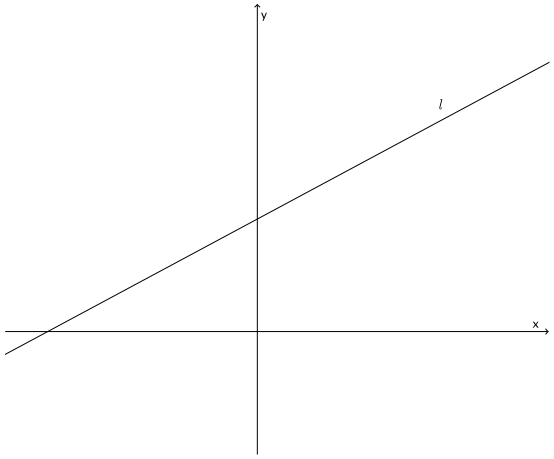

Does the graph of the line shown below have a positive or negative slope? Explain.

© 2014 Common Core, Inc. Some rights reserved. commoncore.org
This work is licensed under a Creative Commons Attribution-NonCommercial-ShareAlike 3.0 Unported License.

3.

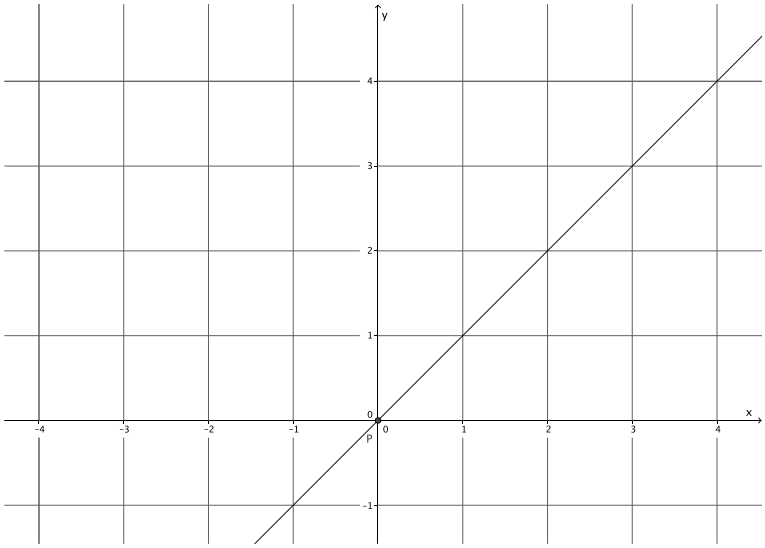

What is the slope of this non-vertical line? Use your transparency if needed.

4.

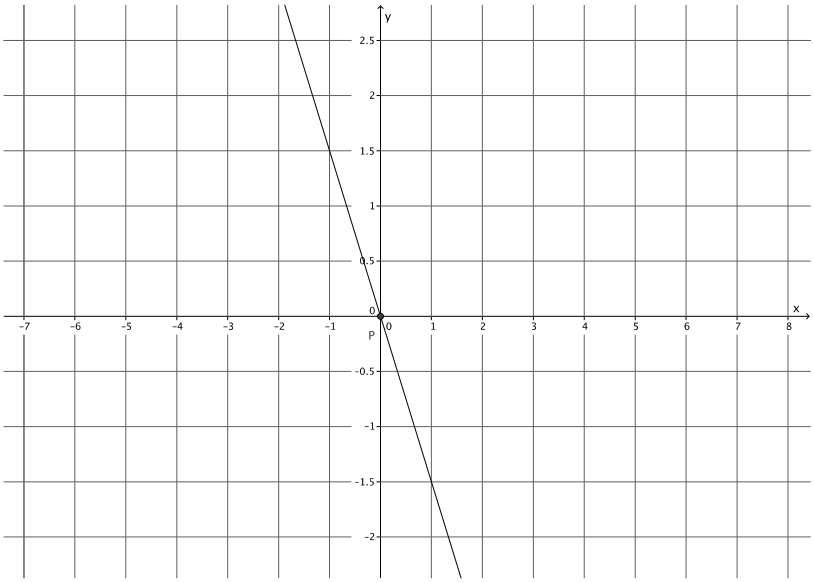

What is the slope of this non-vertical line? Use your transparency if needed.

© 2014 Common Core, Inc. Some rights reserved. commoncore.org
This work is licensed under a Creative Commons Attribution-NonCommercial-ShareAlike 3.0 Unported License.

5.

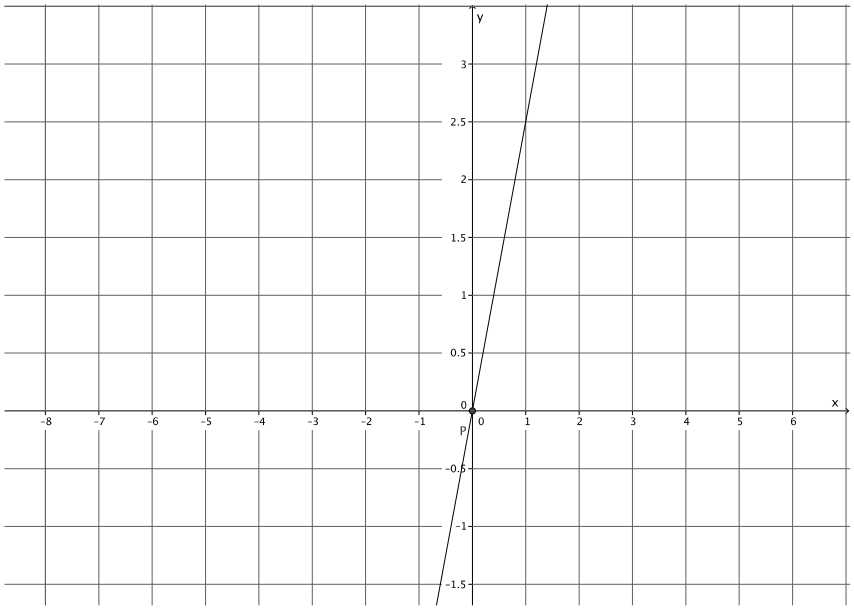

What is the slope of this non-vertical line? Use your transparency if needed.

6.

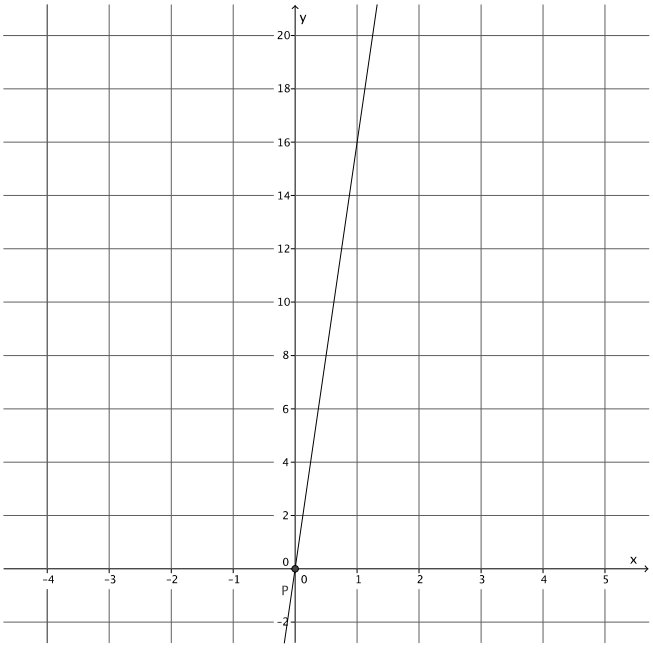

What is the slope of this non-vertical line? Use your transparency if needed.

© 2014 Common Core, Inc. Some rights reserved. commoncore.org
This work is licensed under a Creative Commons Attribution-NonCommercial-ShareAlike 3.0 Unported License.

7.

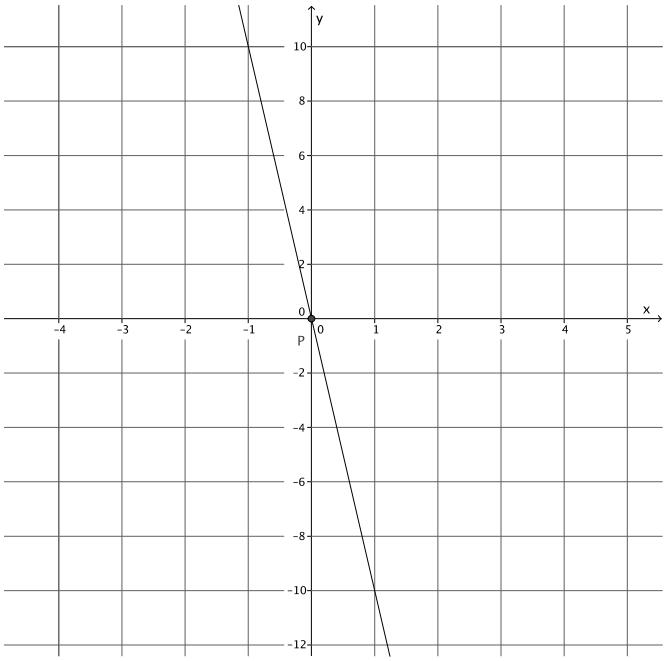

What is the slope of this non-vertical line? Use your transparency if needed.

8.

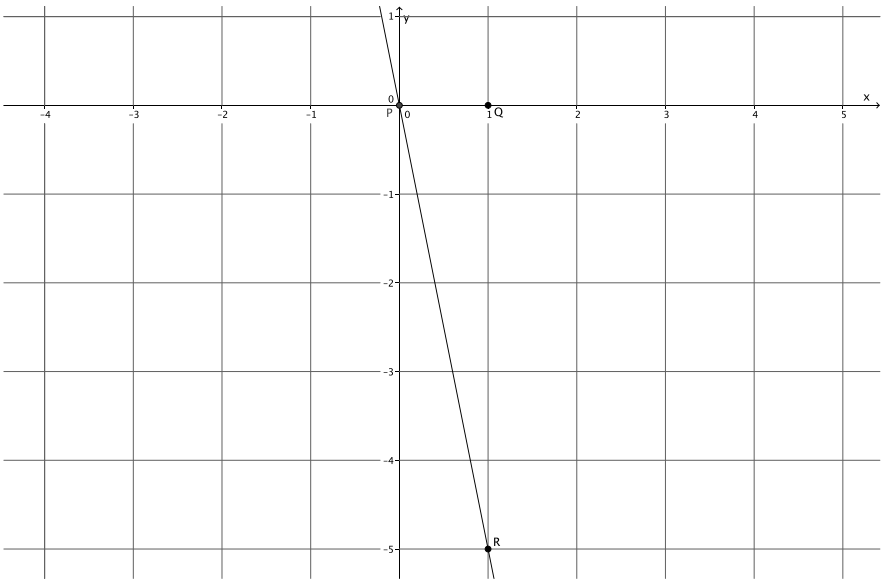

What is the slope of this non-vertical line? Use your transparency if needed.

© 2014 Common Core, Inc. Some rights reserved. commoncore.org
This work is licensed under a Creative Commons Attribution-NonCommercial-ShareAlike 3.0 Unported License.

9.

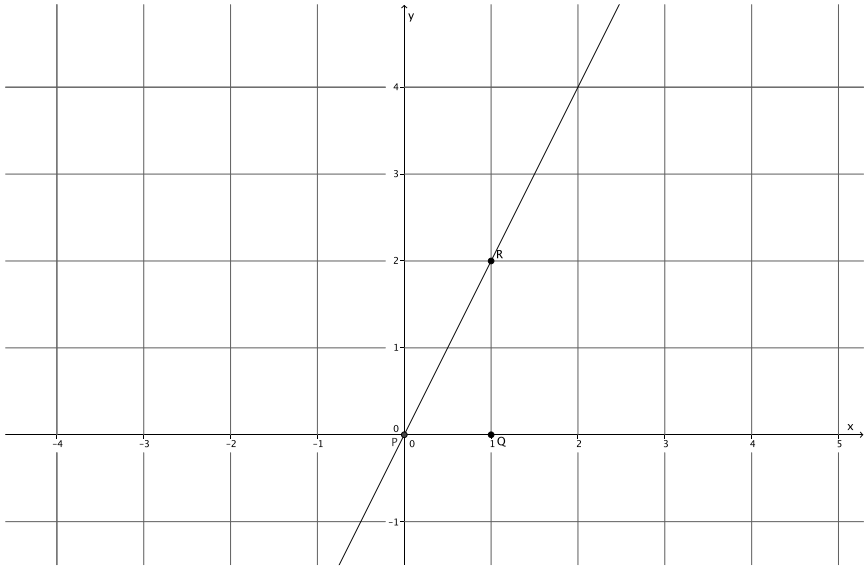

What is the slope of this non-vertical line? Use your transparency if needed.

10.

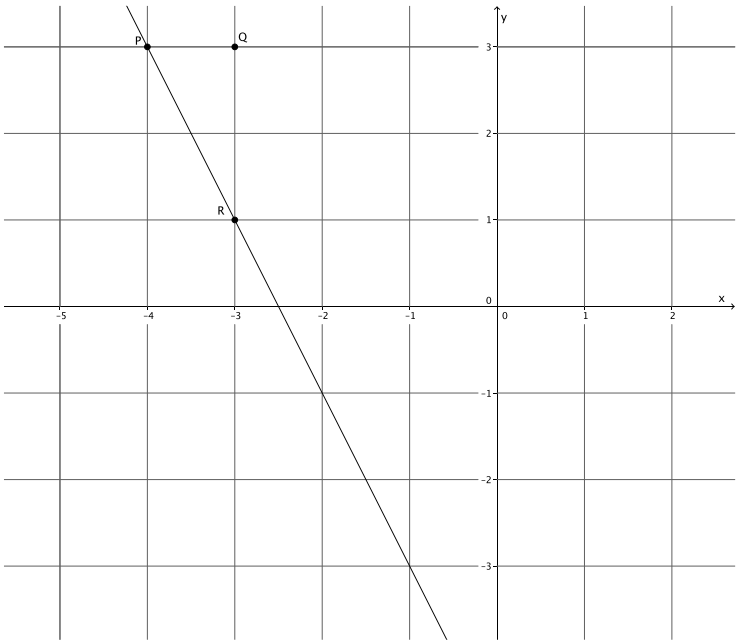

What is the slope of this non-vertical line? Use your transparency if needed.

© 2014 Common Core, Inc. Some rights reserved. commoncore.org
This work is licensed under a Creative Commons Attribution-NonCommercial-ShareAlike 3.0 Unported License.

11.

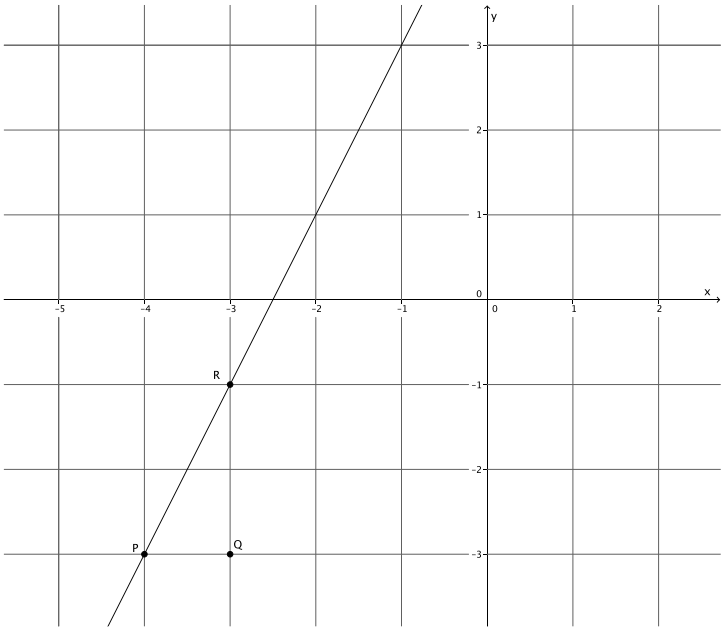

What is the slope of this non-vertical line? Use your transparency if needed.

12.

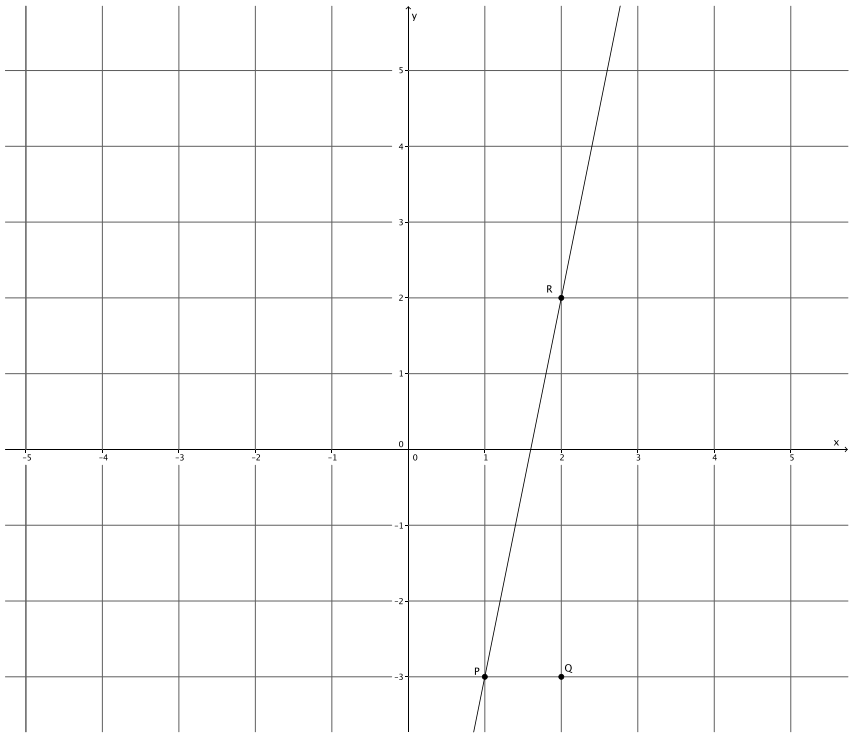

What is the slope of this non-vertical line? Use your transparency if needed.

© 2014 Common Core, Inc. Some rights reserved. commoncore.org
This work is licensed under a Creative Commons Attribution-NonCommercial-ShareAlike 3.0 Unported License.

13.

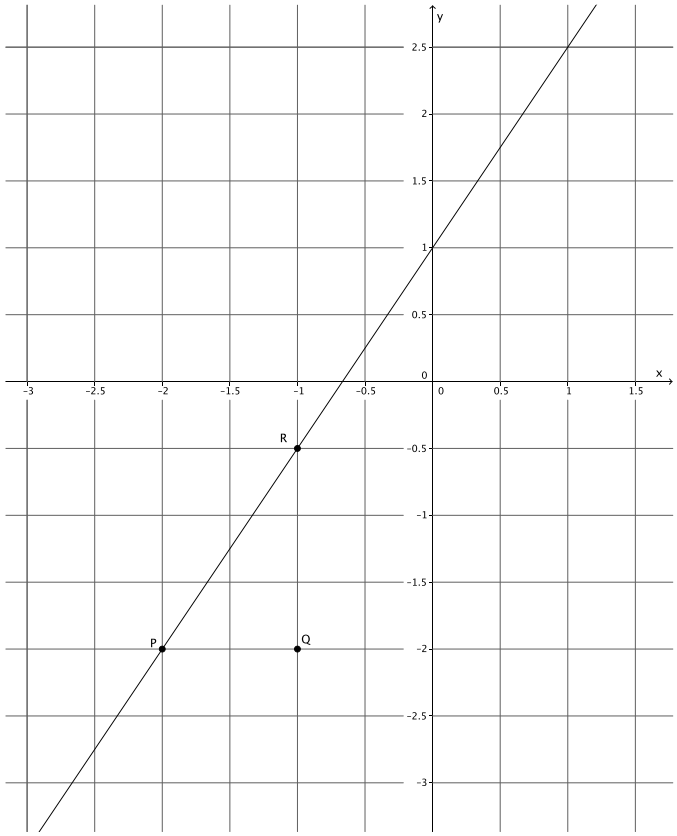

What is the slope of this non-vertical line? Use your transparency if needed.

14.

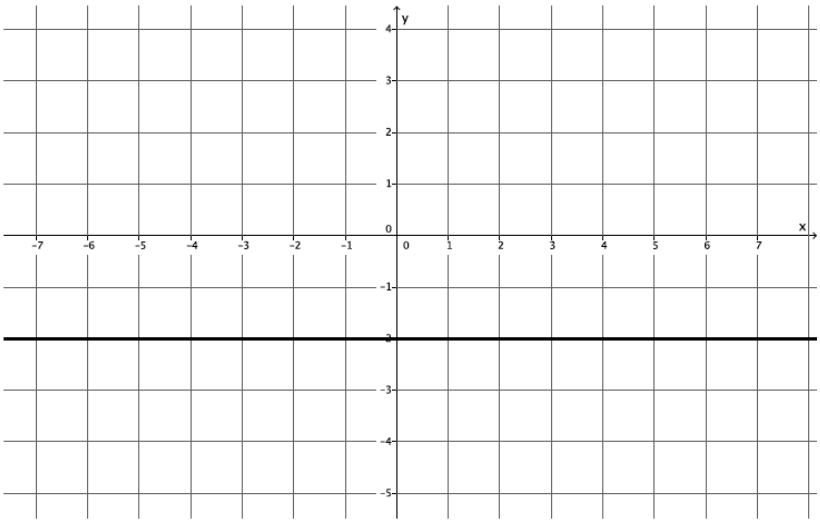

What is the slope of this non-vertical line? Use your transparency if needed.

© 2014 Common Core, Inc. Some rights reserved. commoncore.org
This work is licensed under a Creative Commons Attribution-NonCommercial-ShareAlike 3.0 Unported License.

In Lesson 11, you did the work below involving constant rate problems. Use the table and the graphs provided to answer the questions that follow.

15.

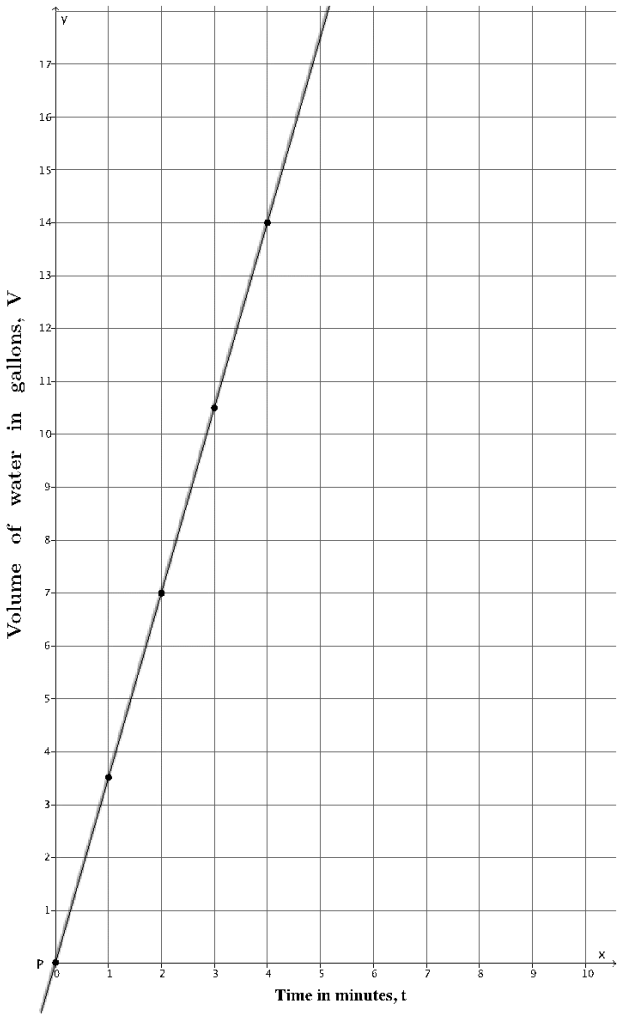

Suppose the volume of water that comes out in three minutes is 10.5 gallons.

t (time in minutes)	Linear equation: $V = \frac{10.5}{3}t$	V (in gallons)
0	$V = \frac{10.5}{3}(0)$	0
1	$V = \frac{10.5}{3}(1)$	$\frac{10.5}{3} = 3.5$
2	$V = \frac{10.5}{3}(2)$	$\frac{21}{3} = 7$
3	$V = \frac{10.5}{3}(3)$	$\frac{31.5}{3} = 10.5$
4	$V = \frac{10.5}{3}(4)$	$\frac{42}{3} = 14$

a. How many gallons of water flow out of the faucet per minute? In other words, what is the unit rate of water flow?

b. Assume that the graph of the situation is a line, as shown in the graph. What is the slope of the line?

© 2014 Common Core, Inc. Some rights reserved. commoncore.org
This work is licensed under a Creative Commons Attribution-NonCommercial-ShareAlike 3.0 Unported License.

16.

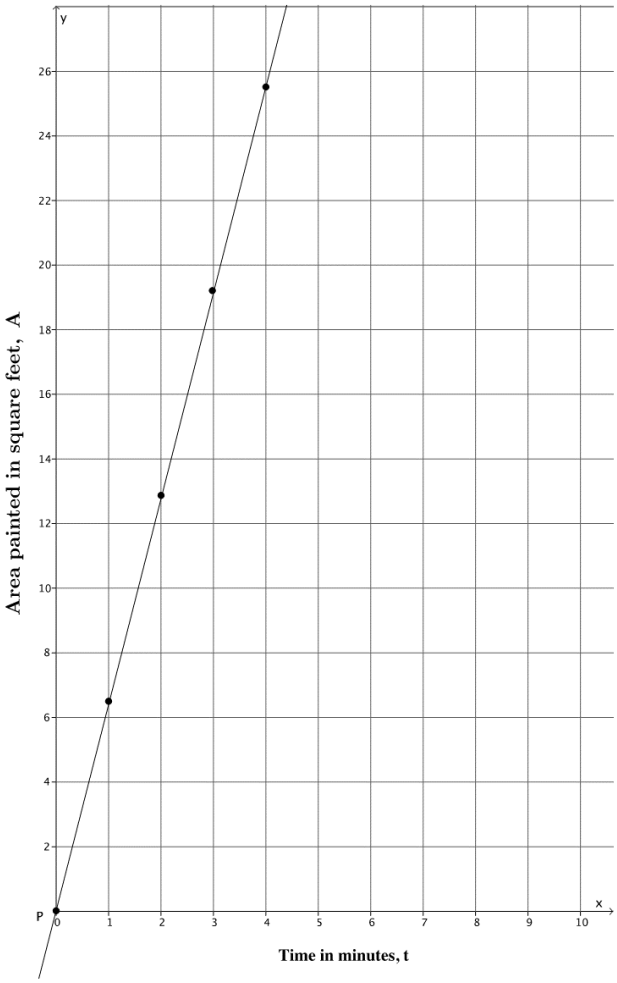

Emily paints at a constant rate. She can paint 32 square feet in five minutes.

t (time in minutes)	Linear equation: $A = \frac{32}{5}t$	A (area painted in square feet)
0	$A = \frac{32}{5}(0)$	0
1	$A = \frac{32}{5}(1)$	$\frac{32}{5} = 6.4$
2	$A = \frac{32}{5}(2)$	$\frac{64}{5} = 12.8$
3	$A = \frac{32}{5}(3)$	$\frac{96}{5} = 19.2$
4	$A = \frac{32}{5}(4)$	$\frac{128}{5} = 25.6$

a. How many square feet can Emily paint in one minute? In other words, what is her unit rate of painting?

b. Assume that the graph of the situation is a line, as shown in the graph. What is the slope of the line?

© 2014 Common Core, Inc. Some rights reserved. commoncore.org
This work is licensed under a Creative Commons Attribution-NonCommercial-ShareAlike 3.0 Unported License.

17.

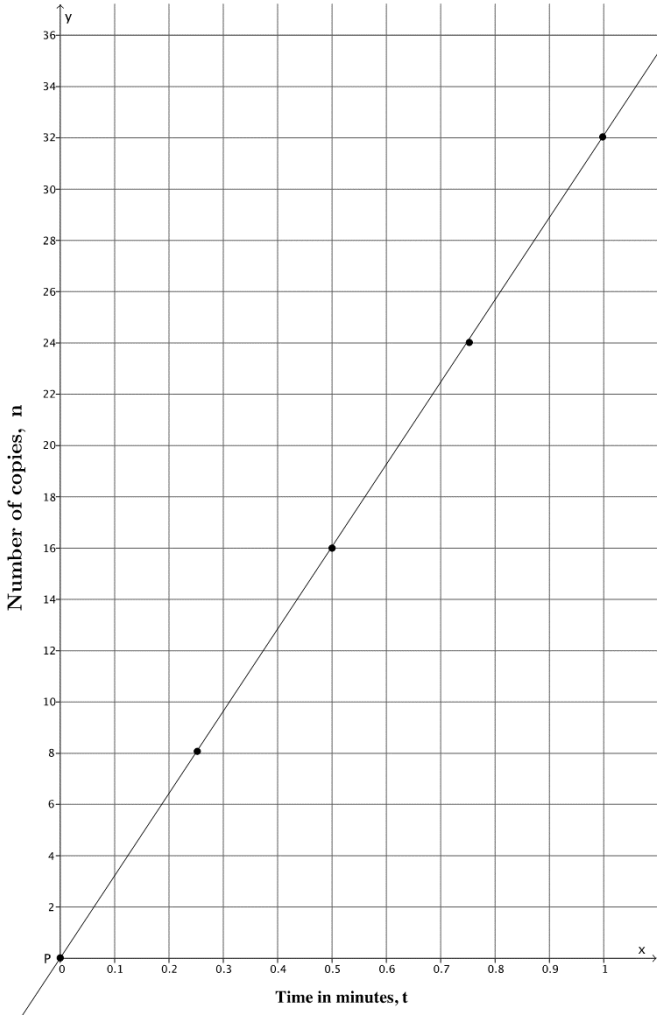

A copy machine makes copies at a constant rate. The machine can make 80 copies in $2\frac{1}{2}$ minutes.

t (time in minutes)	Linear equation: $n = 32t$	n (number of copies)
0	$n = 32(0)$	0
0.25	$n = 32(0.25)$	8
0.5	$n = 32(0.5)$	16
0.75	$n = 32(0.75)$	24
1	$n = 32(1)$	32

a. How many copies can the machine make each minute? In other words, what is the unit rate of the copy machine?

b. Assume that the graph of the situation is a line, as shown in the graph. What is the slope of the line?

© 2014 Common Core, Inc. Some rights reserved. commoncore.org
This work is licensed under a Creative Commons Attribution-NonCommercial-ShareAlike 3.0 Unported License.